# Rounding to Hundred

Circle each number on the number line and then determine what it would be rounded to the nearest hundred.

EXAMPLE

1) 197

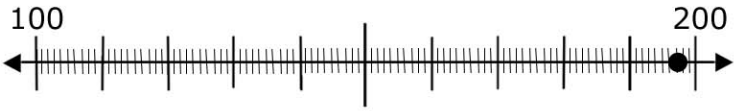


200

2)

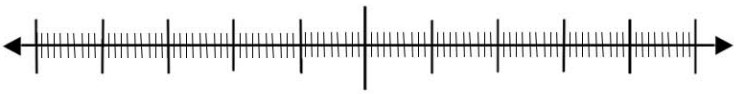

3)

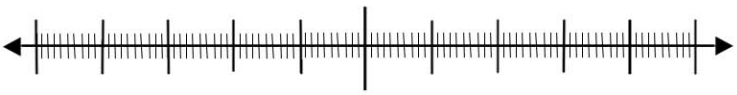

4)

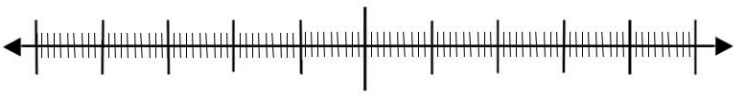

5)

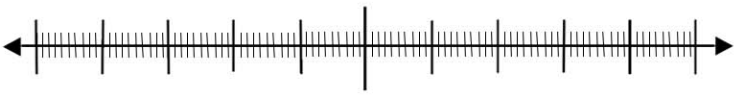

6)

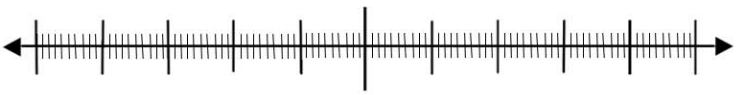

7)

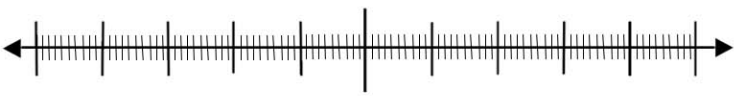

8)

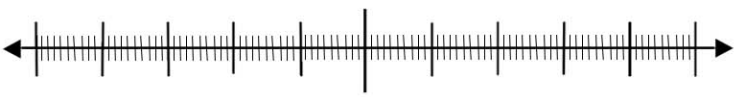

9)

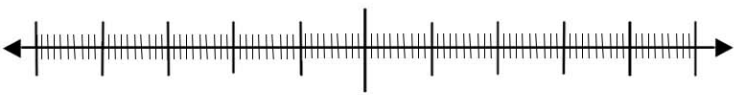

10)

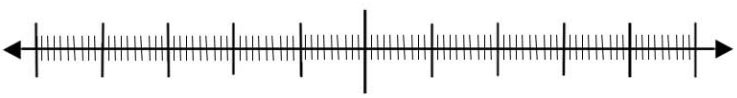

www.planet12sun.com